Question 1

· Complete the following sentence: The correct name for "dark" areas on an ultrasound image is:

_____

· Complete the following sentence: The correct name for "bright" areas on an ultrasound image is:

_____

Question 2

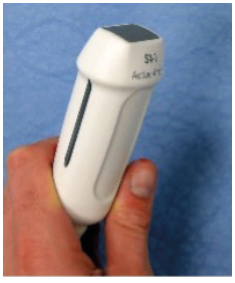

Which **transducer** is shown here?

Transducer:

Question 3

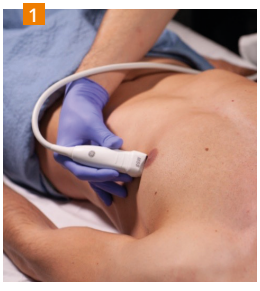

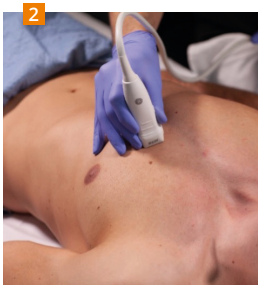

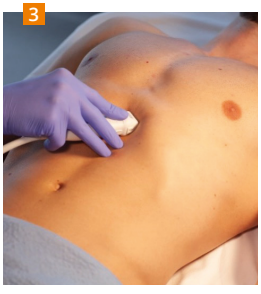

Which **sectional scan planes** are shown here? Label them on the images:

1. Sectional scan plane:
2. Sectional scan plane:
3. Sectional scan plane:

Question 4

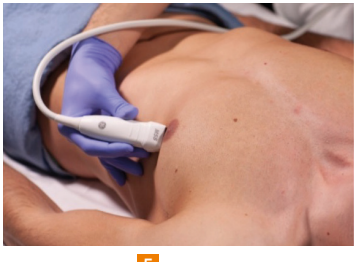

Which **ultrasound image results** from the **scanning approach** seen here?

1: ☐ 2: ☐ 3: ☐ 4: ☐ 5: ☐

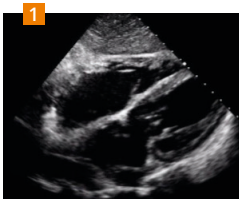

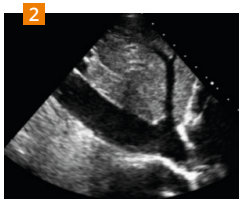

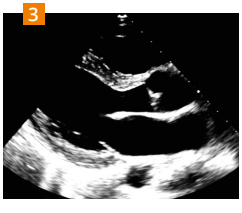

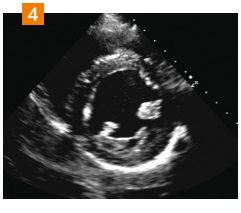

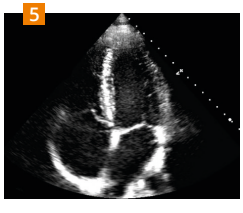

Question 5

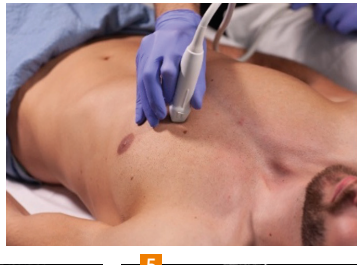

Which **image** on the **ultrasound simulator results** from the **scanning approach** seen here?

1: ☐ 2: ☐ 3: ☐ 4: ☐ 5: ☐

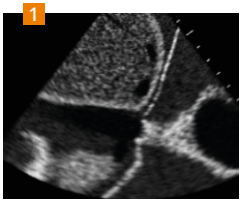

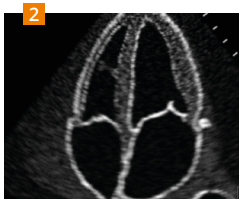

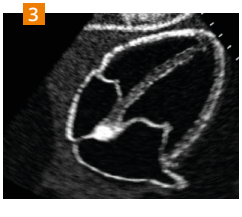

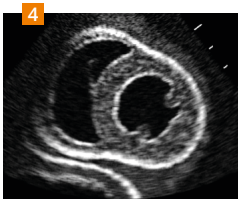

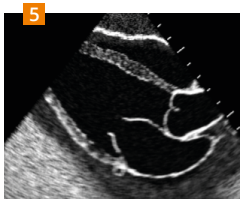

Question 6

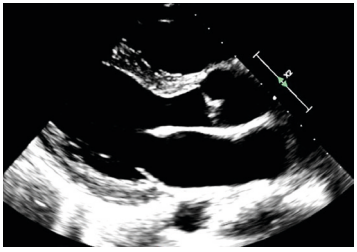

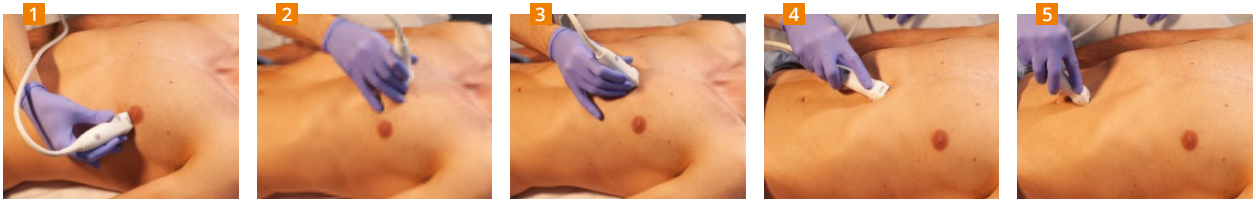

Through which **scanning approach** is the **ultrasound image**, seen here, obtained?

1: ☐ 2: ☐ 3: ☐ 4: ☐ 5: ☐

Question 7

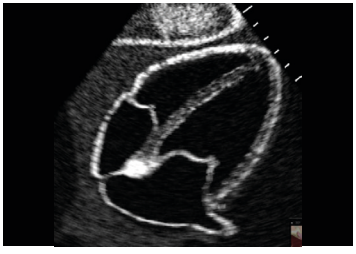

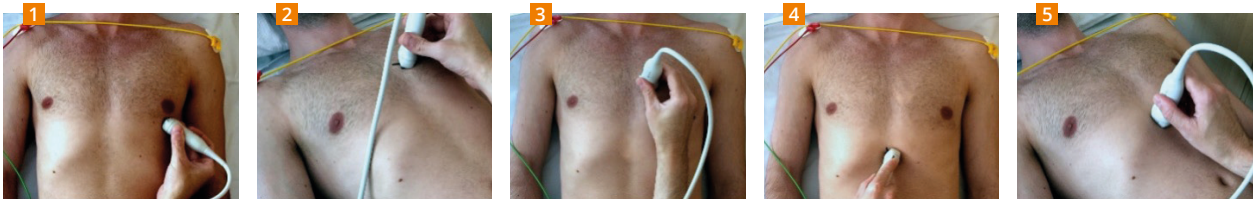

Through which **scanning approach** is the **image** on the **ultrasound simulator**, seen here, obtained?

1: ☐ 2: ☐ 3: ☐ 4: ☐ 5: ☐

Question 8

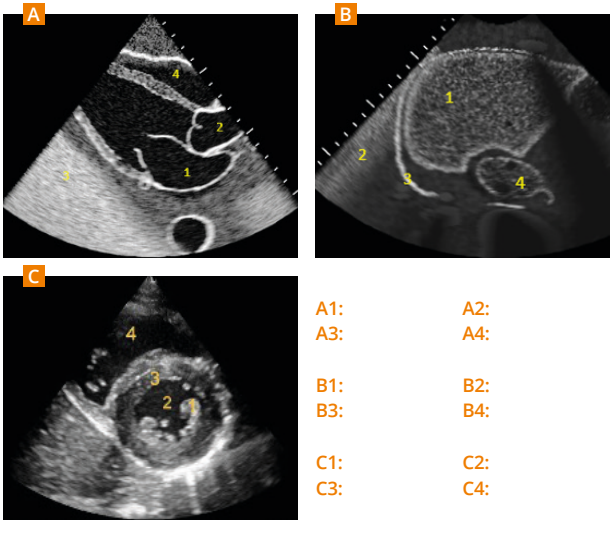

Which **structures** are marked on the image? Describe exactly.

A1: A2:
A3: A4:

B1: B2:
B3: B4:

C1: C2:
C3: C4:

Question 9

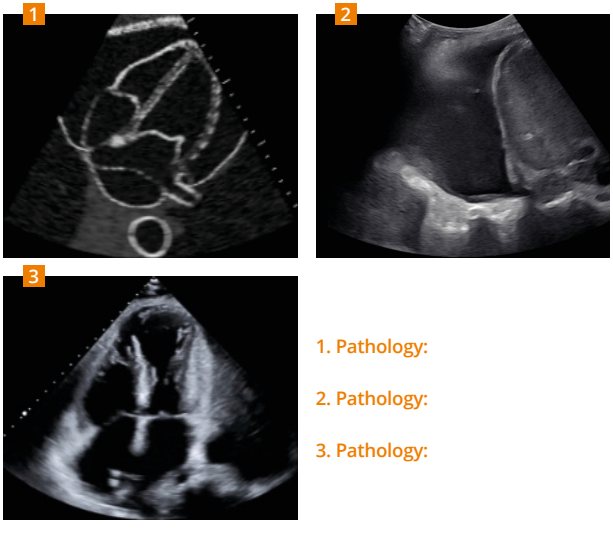

Which **pathologies** are marked on the image? Describe exactly.

1. Pathology:

2. Pathology:

3. Pathology: